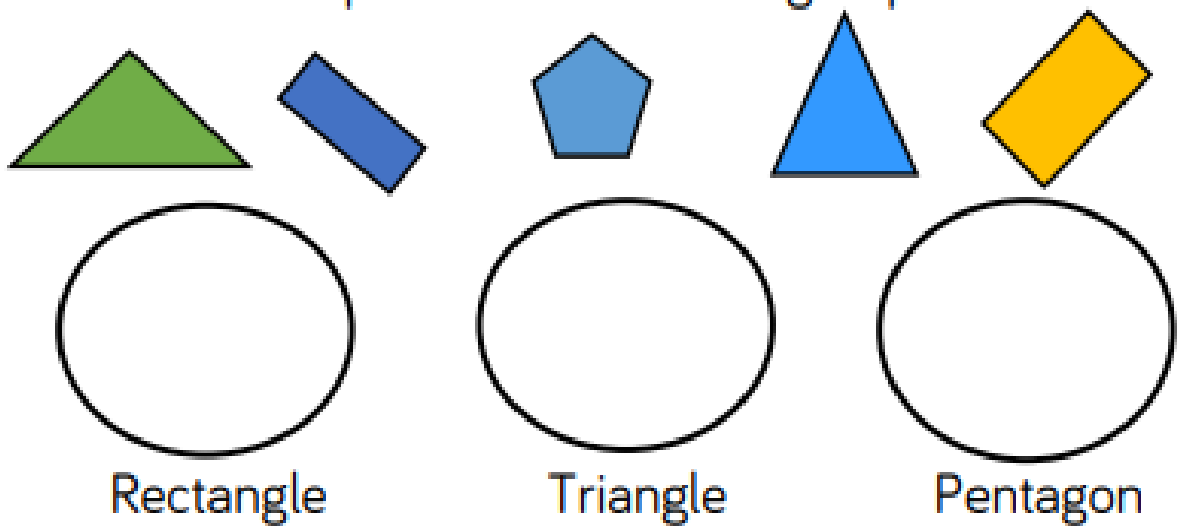

Sort the 2-D shapes into the correct group:

How have the shapes been sorted?

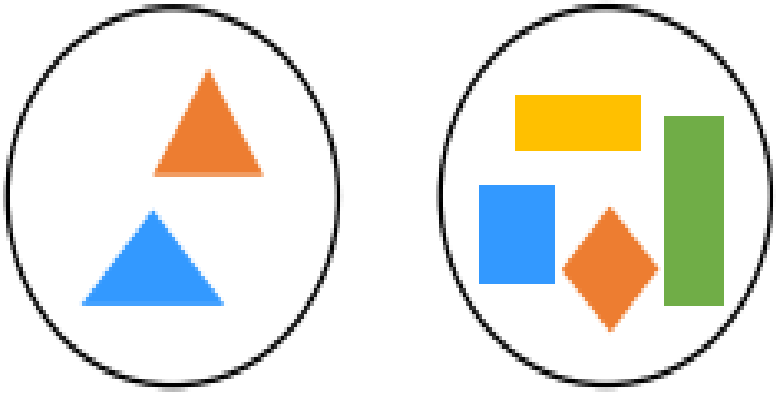

How have the shapes been sorted?

Feb 10-15:58

Whitney sorted her shapes by the number of sides.

What shapes could belong to each group?

4 sides	Not 4 sides

Feb 10-15:59

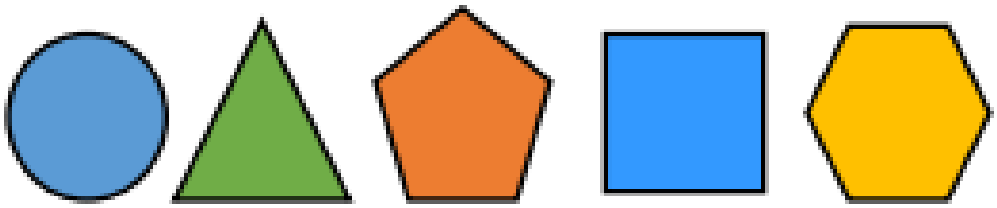

Ron sorted the shapes in order of the number of sides. Has he ordered them correctly?
Explain why.

Feb 10-16:07

Which shape is in the wrong set?
Explain why.

Vertical line of symmetry	No vertical line of symmetry
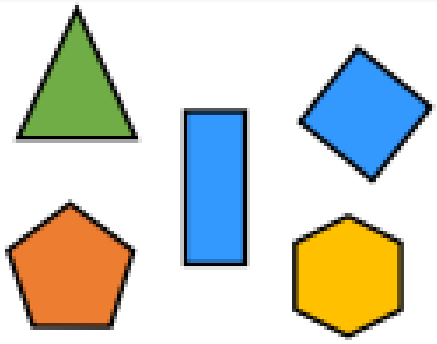	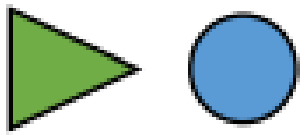

Feb 10-16:07

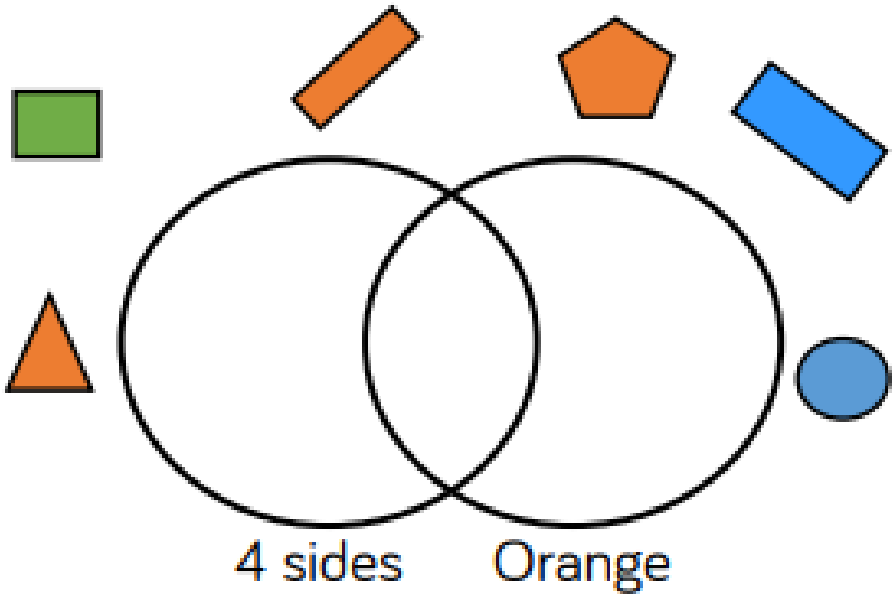

Where should these shapes go in the Venn diagram?

Create your own labels and sort the shapes in a different way.

Feb 10-16:08

Tasks: Use the shapes provided to sort using your own criteria.

p 50 WRM booklet

Feb 10-16:08

Feb 25-16:05