Year 2 Statistics

White Rose Maths

Name _____

1 Rosie draws a tally chart for the hair colour of the children in her class.

Hair colour	Tally	Number
Brown	卌 卌 |||	
Blonde		11
Black	卌 |	6
Ginger	||	2

How many children have brown hair?

_____ children (1 mark)

Complete the tally for children with blonde hair. (1 mark)

How many children are in Rosie's class?

_____ children (1 mark)

2

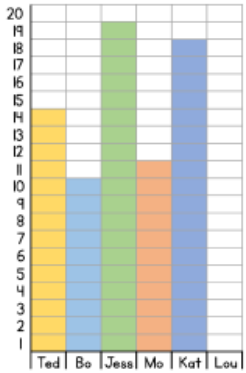

The children in class 2 have a competition.
They count how many balls go through a hoop in 1 minute.
The diagram shows the results.

Who gets the most balls through the hoop?

_____ (1 mark)

How many more balls does Kat get through the hoop than Mo?

_____ (1 mark)

Lou gets 5 balls through the hoop.
Show this information on the block diagram. (1 mark)

Activity needed for today

What have we learned so far....

Tally charts:

Fruit	Votes
Apple	𝍸 III
Banana	𝍸 𝍸 III
Peach	𝍸 IIII
Pear	𝍸

pictograms 1-1

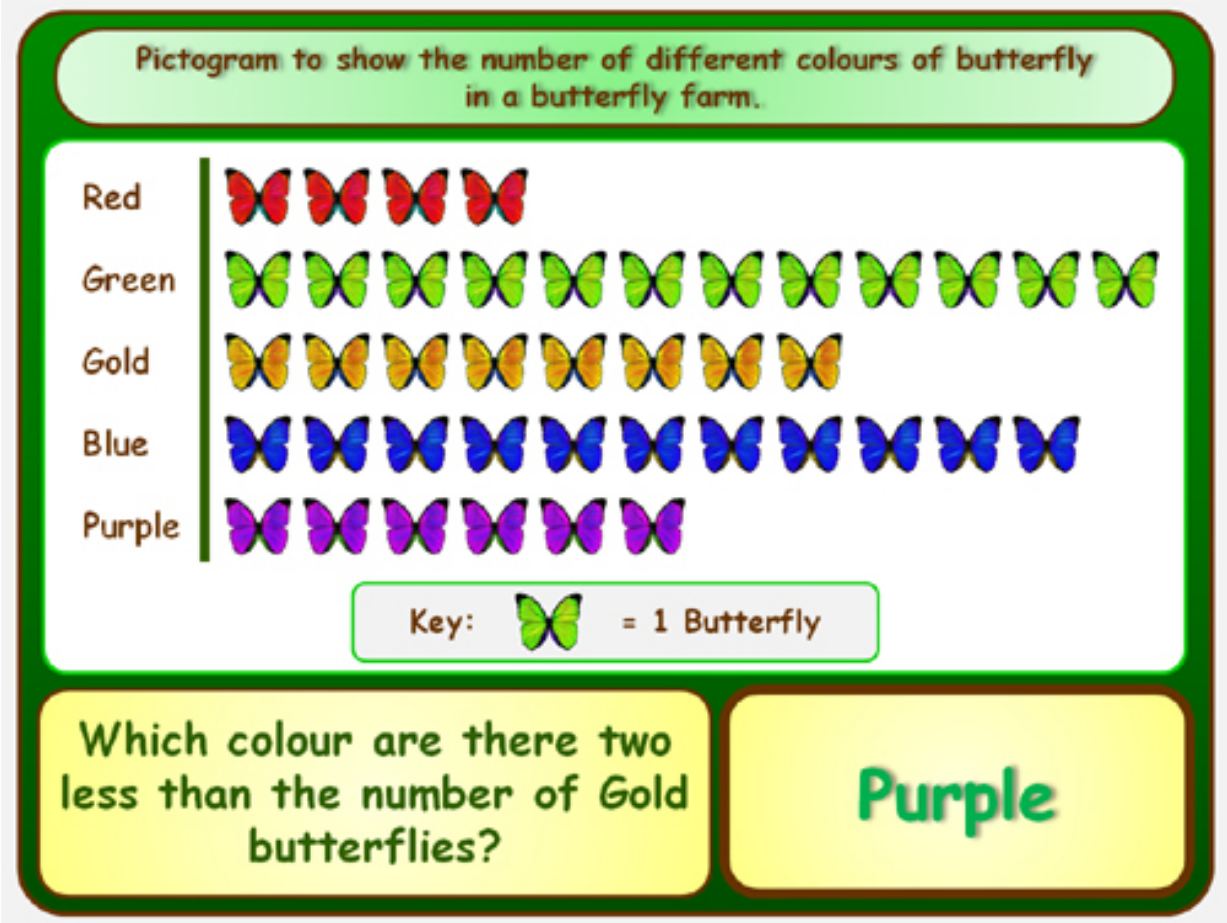

pictograms 2,5,10

Day	Number of apples sold
Monday	🍏🍏🍏🍏🍏🍏
Tuesday	🍏🍏🍏
Wednesday	🍏🍏🍏🍏🍏🍏🍏
Thursday	🍏🍏
Friday	🍏🍏🍏🍏🍏🍏
Saturday	🍏🍏🍏🍏🍏🍏🍏🍏🍏🍏🍏
Sunday	

Key: 🍏 = 2 apples

block diagrams

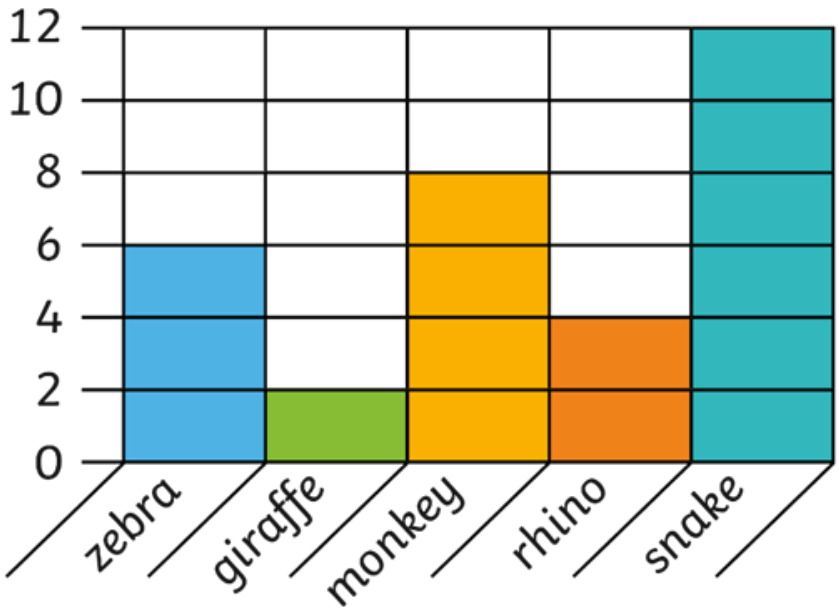